BEE - MATH

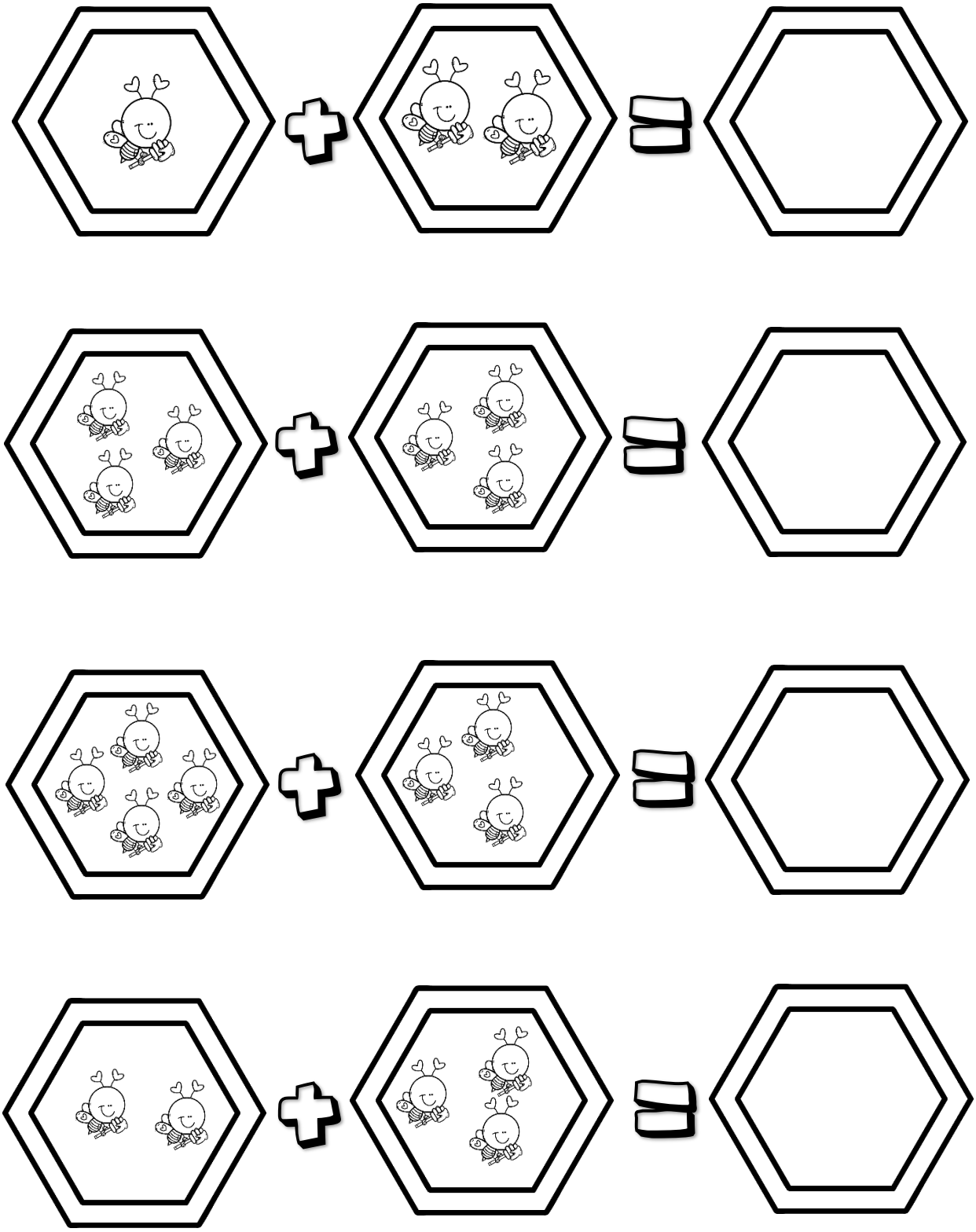

Κάνε τις προσθέσεις!

LET'S CELEBRATE TOGETHER

BEE - MATH

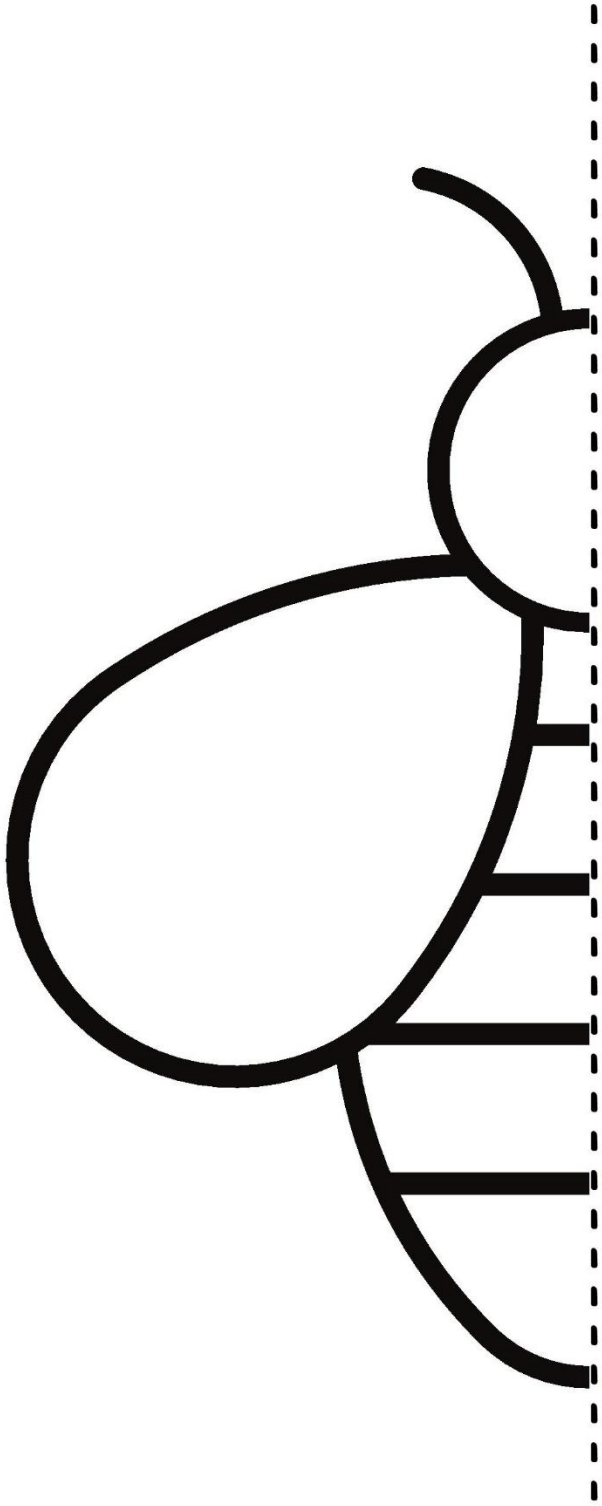

Συμμετρία – Μπορείς να ολοκληρώσεις τη μ[ε]λισσα;

LET'S CELEBRATE TOGETHER

BEE - MATH

Πόσες είναι οι μελισσούλες;

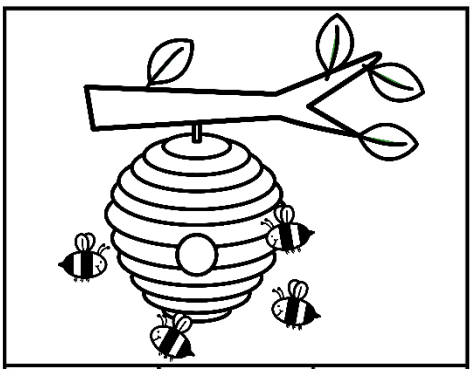

3	5	4

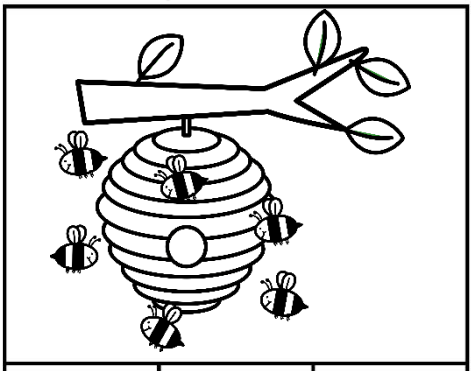

6	5	4

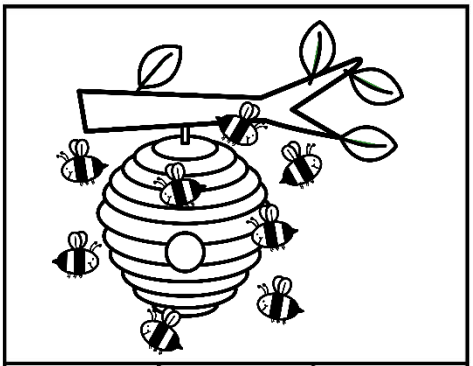

7	8	9

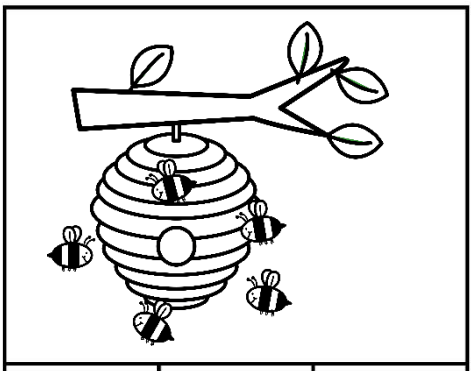

6	5	4

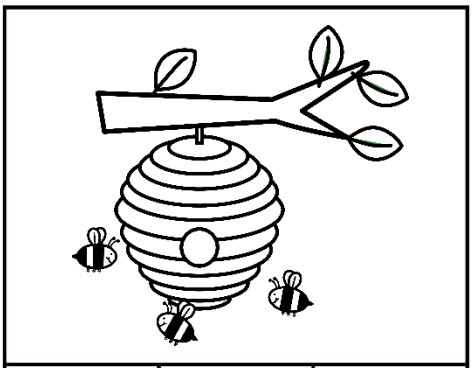

4	5	3

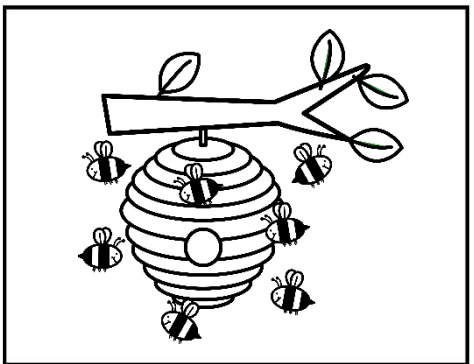

7	8	6

LET'S CELEBRATE TOGETHER